Tusind-ben-tal

Tal fra 0 til 20

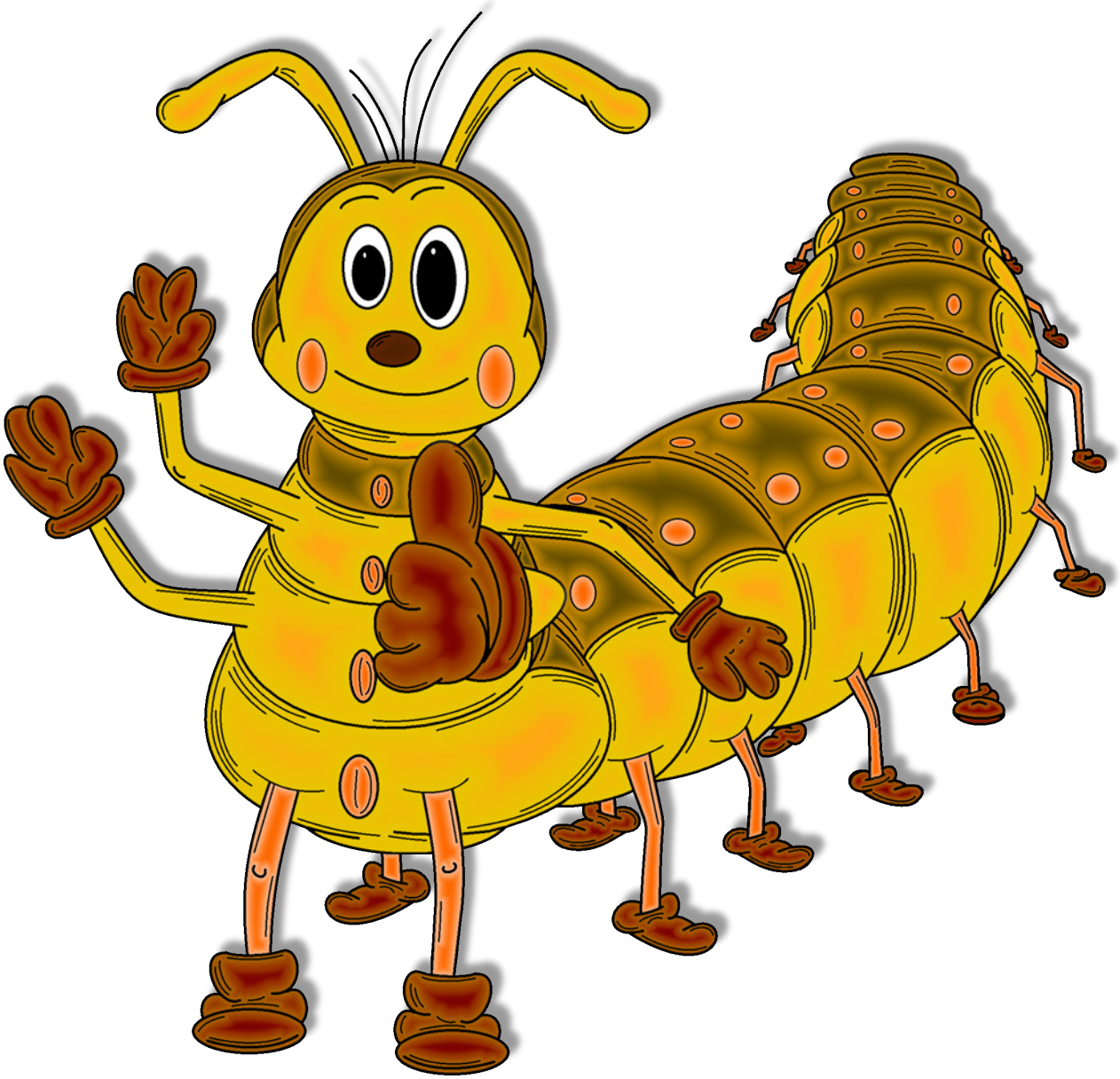

Tilhører: Klasse:

Sidst rettet: 15-08-2024

Opgavemappen.nu ©
Lyd, tekst & illustration

Tælle

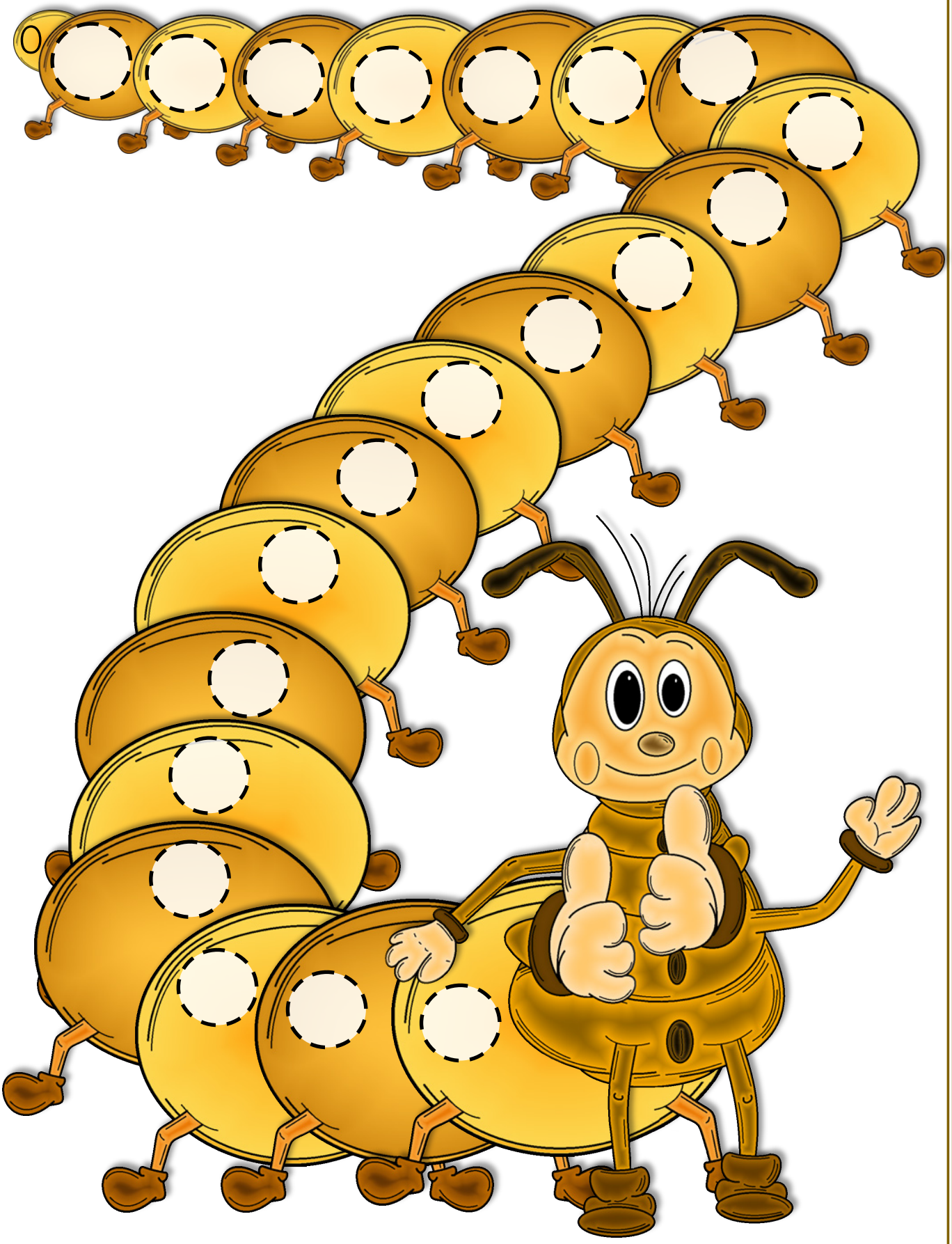

0-20 Talrækkefølgen

Skriv tallene fra 1-20 i tusindbenets krop.

Opgavemappen.nu ©
Lyd, tekst & illustration

Tælle

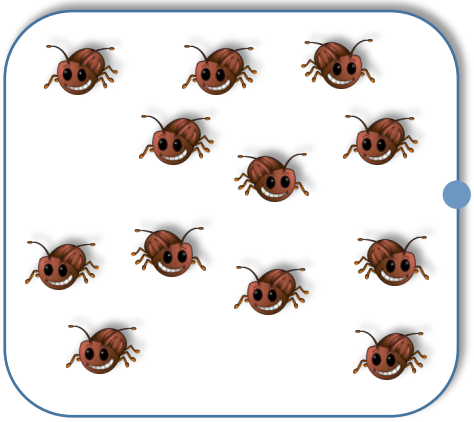

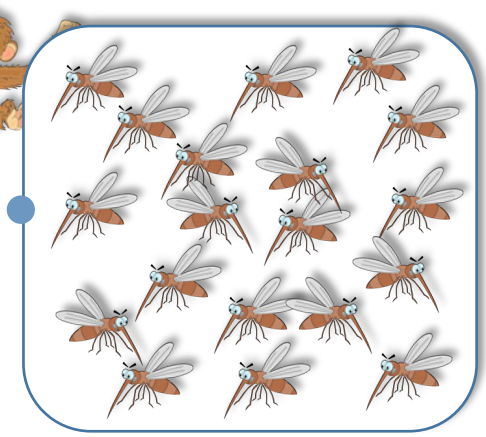

0-20 Talrækkefølgen

Tæl dyrene og tegn en lige streg over til det rigtige tal.

16

12

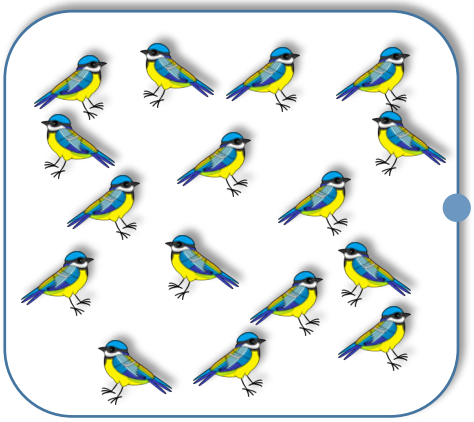

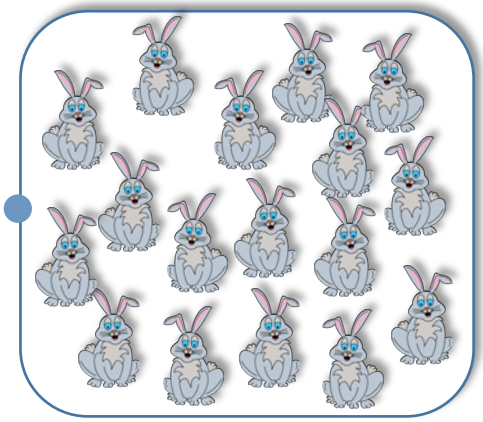

19

9

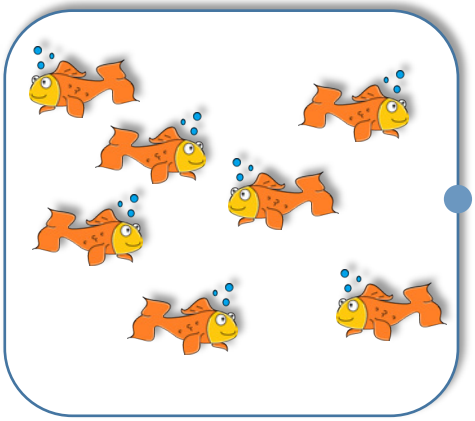

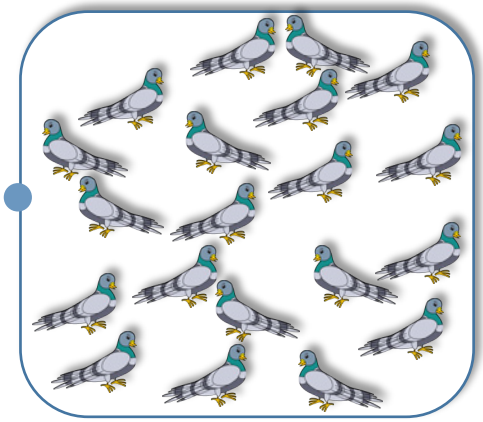

13

17

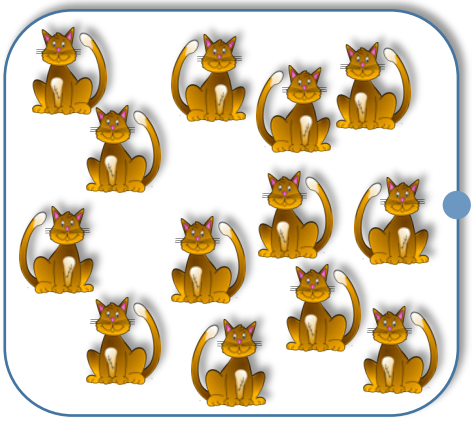

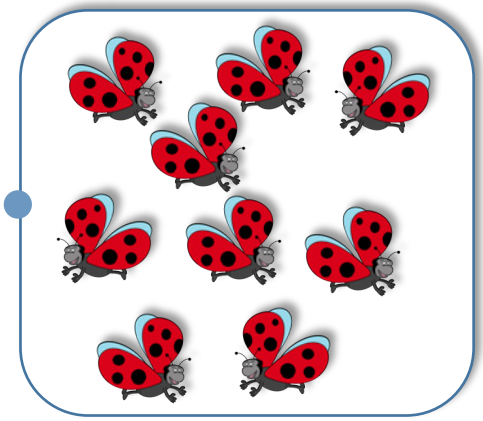

20

7

Opgavemappen.nu ©
Lyd, tekst & illustration

Tælle

0-20 Talrækkefølgen

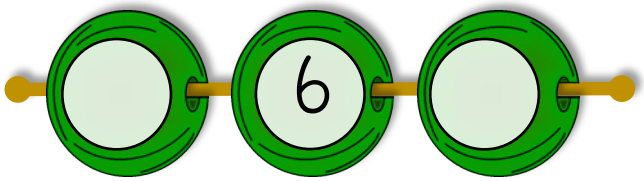

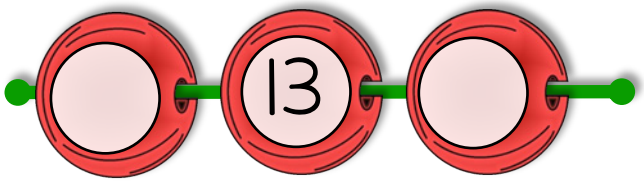

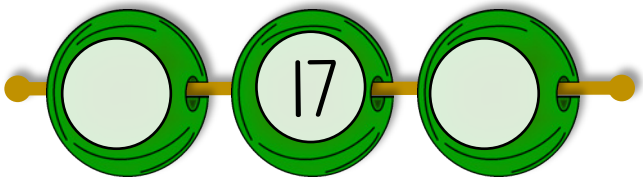

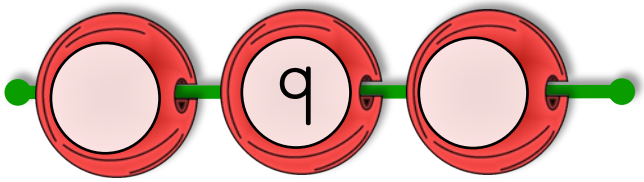

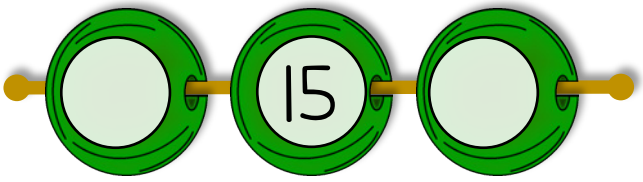

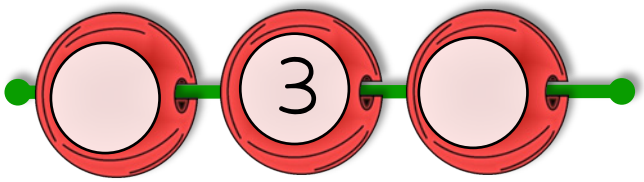

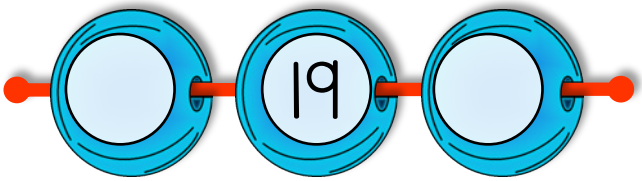

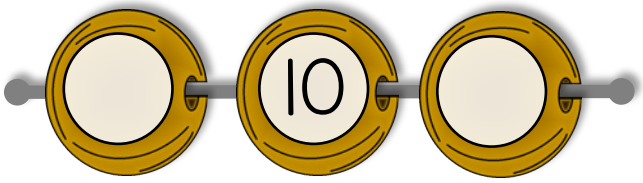

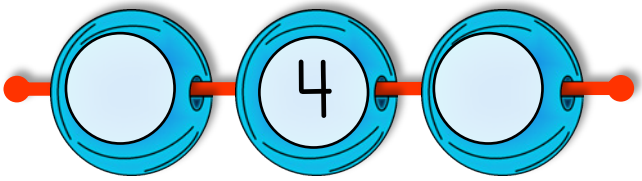

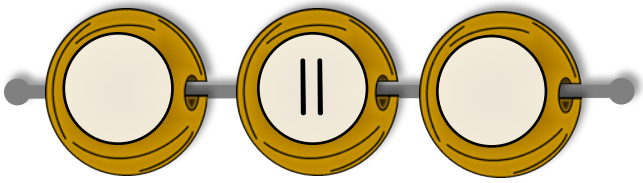

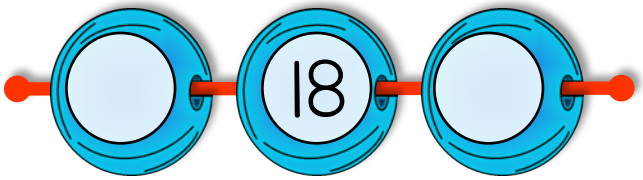

Skriv det tal der kommer før og efter tallet.

Opgavemappen.nu ©
Lyd, tekst & illustration

Tælle

0-20 Talrækkefølgen

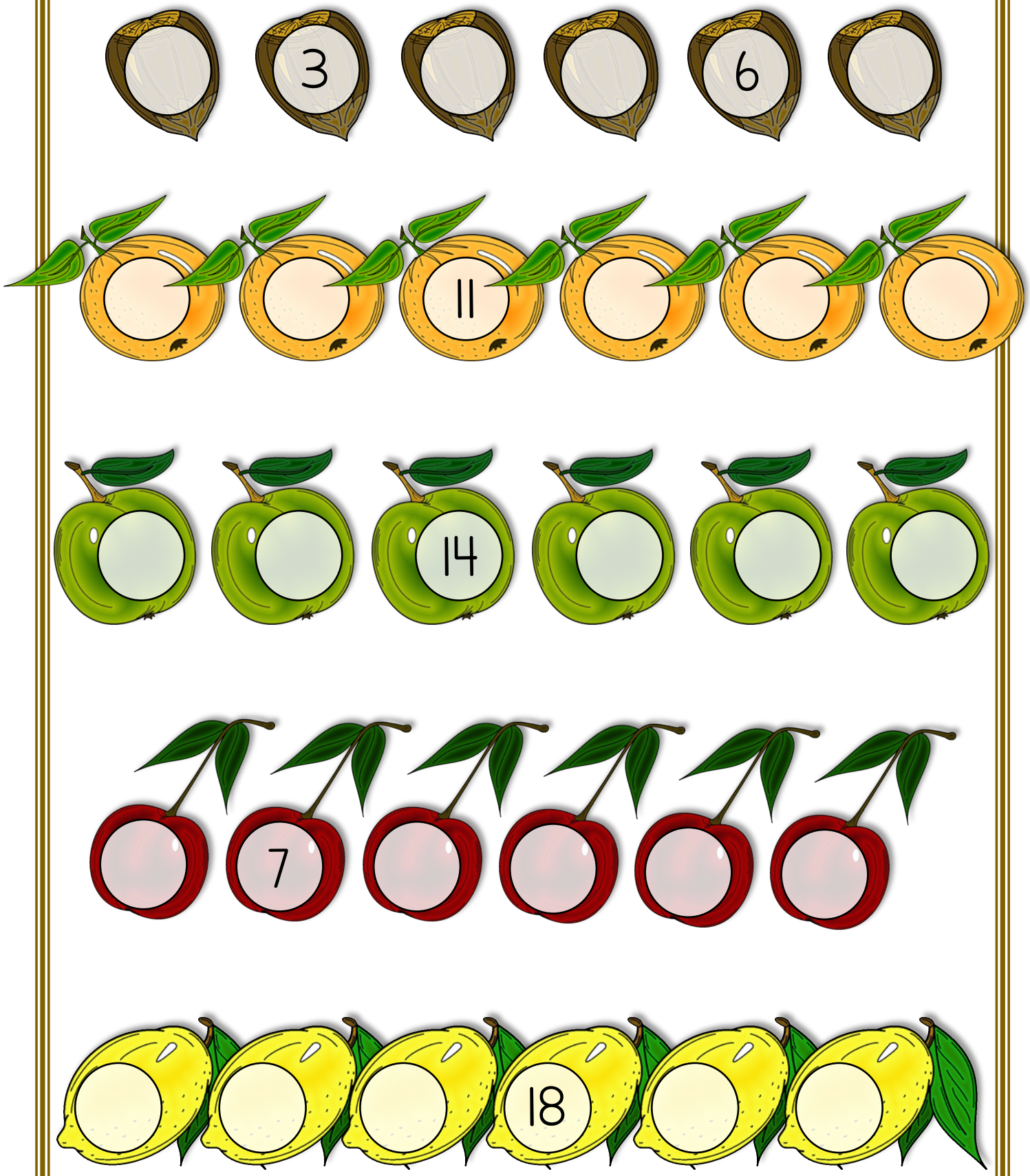

Skriv de manglende tal i linjerne .

Opgavemappen.nu ©
Lyd, tekst & illustration

Tælle

0-20 Talrækkefølgen

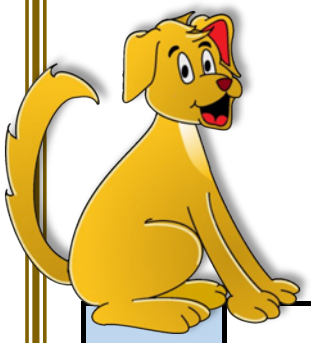

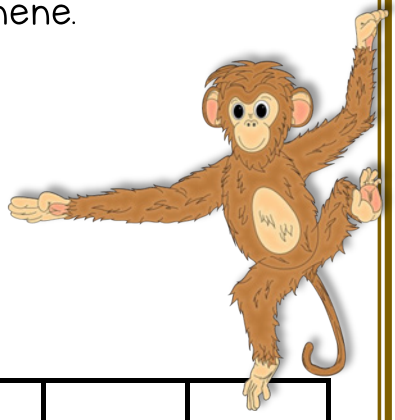

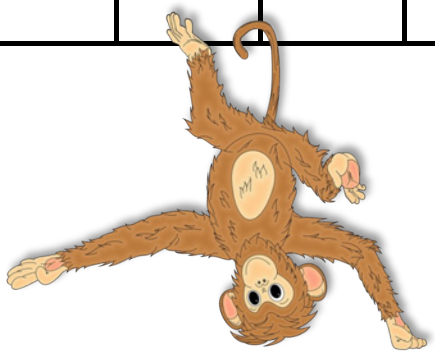

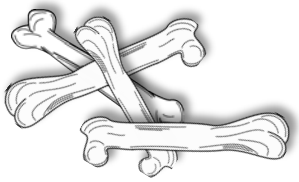

Brug talrækken fra 1 til 20 til at finde vejen til kødbenene.

Start	2	9	3	11	13	14	12	19
1	6	11	8	10	3	15	9	1
2	3	4	9	15	10	12	6	19
8	9	5	15	13	14	15	11	13
11	7	6	8	12	6	16	19	14
10	8	9	10	11	15	17	18	11
12	13	10	6	8	12	13	19	16
16	6	12	14	16	17	19	20	15
17	19	13	9	11	18	20	Mål	14

Opgavemappen.nu ©
Lyd, tekst & illustration

Tælle

0-20 Talrækkefølgen

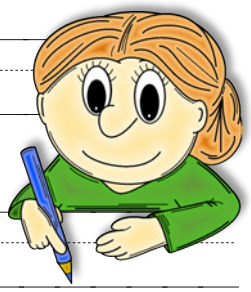

Stav og skriv tallene fra 11 - 20.

elleve -

tolv -

tretten -

fjorten -

femten -

seksten -

sytten -

atten -

nitten -

tyve -

Opgavemappen.nu ©
Lyd, tekst & illustration

Tælle

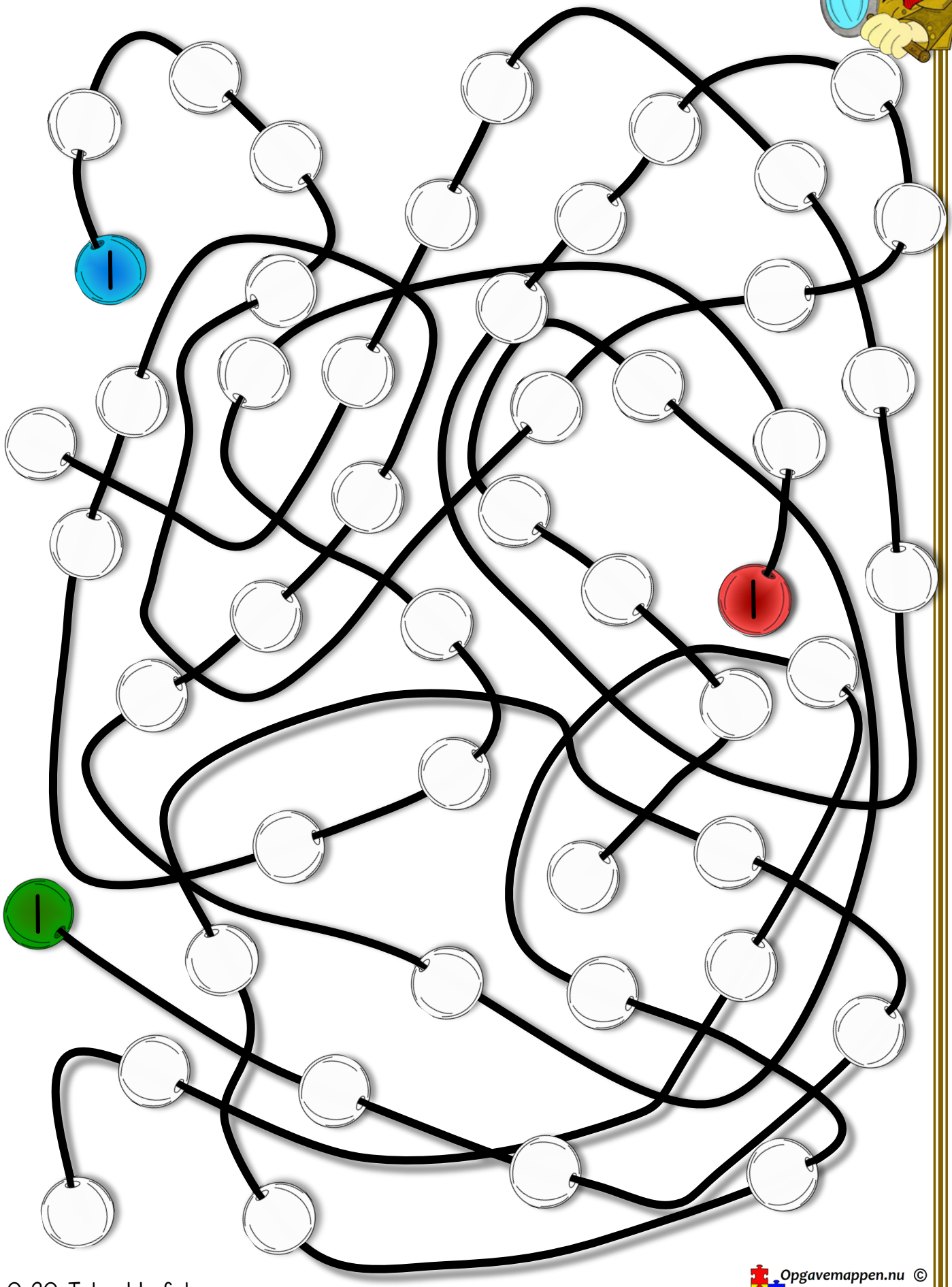

Skriv tallinjerne færdige og farv perlerne i samme farve…

Opgavemappen.nu ©
Lyd, tekst & illustration

Størst og mindst

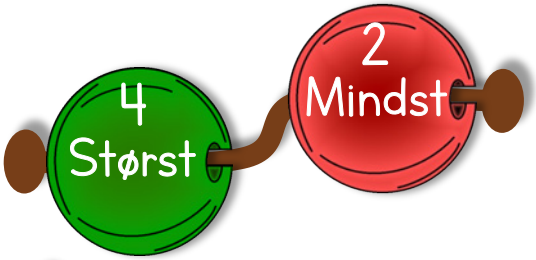

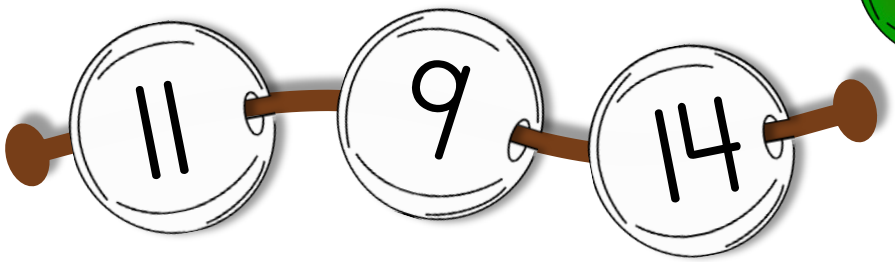

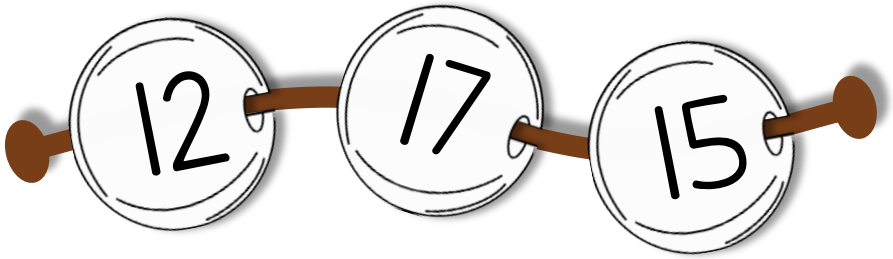

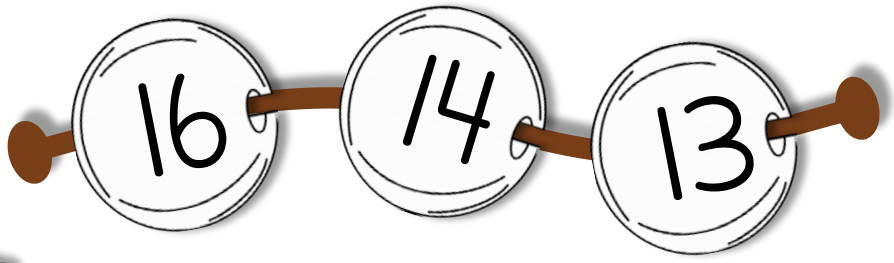

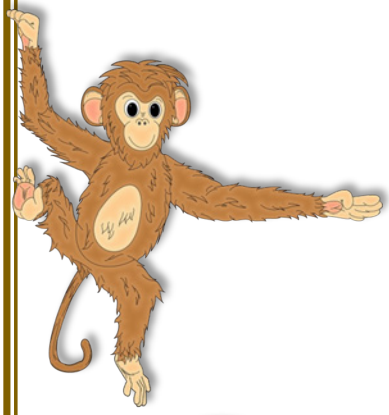

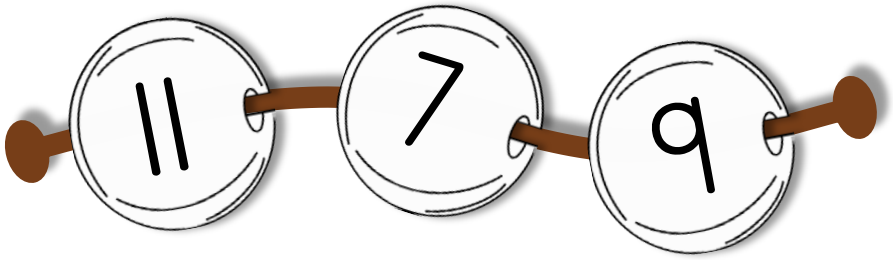

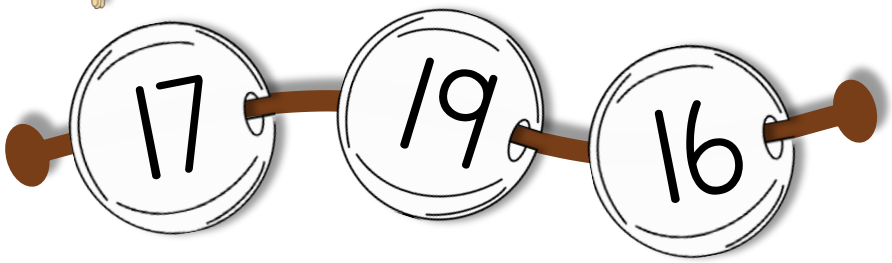

0-20 Talrækkefølgen

Farv det højeste tal grønt og det mindste rødt.

Opgavemappen.nu ©
Lyd, tekst & illustration

Lige og ulige tal

0-20 Talrækkefølgen

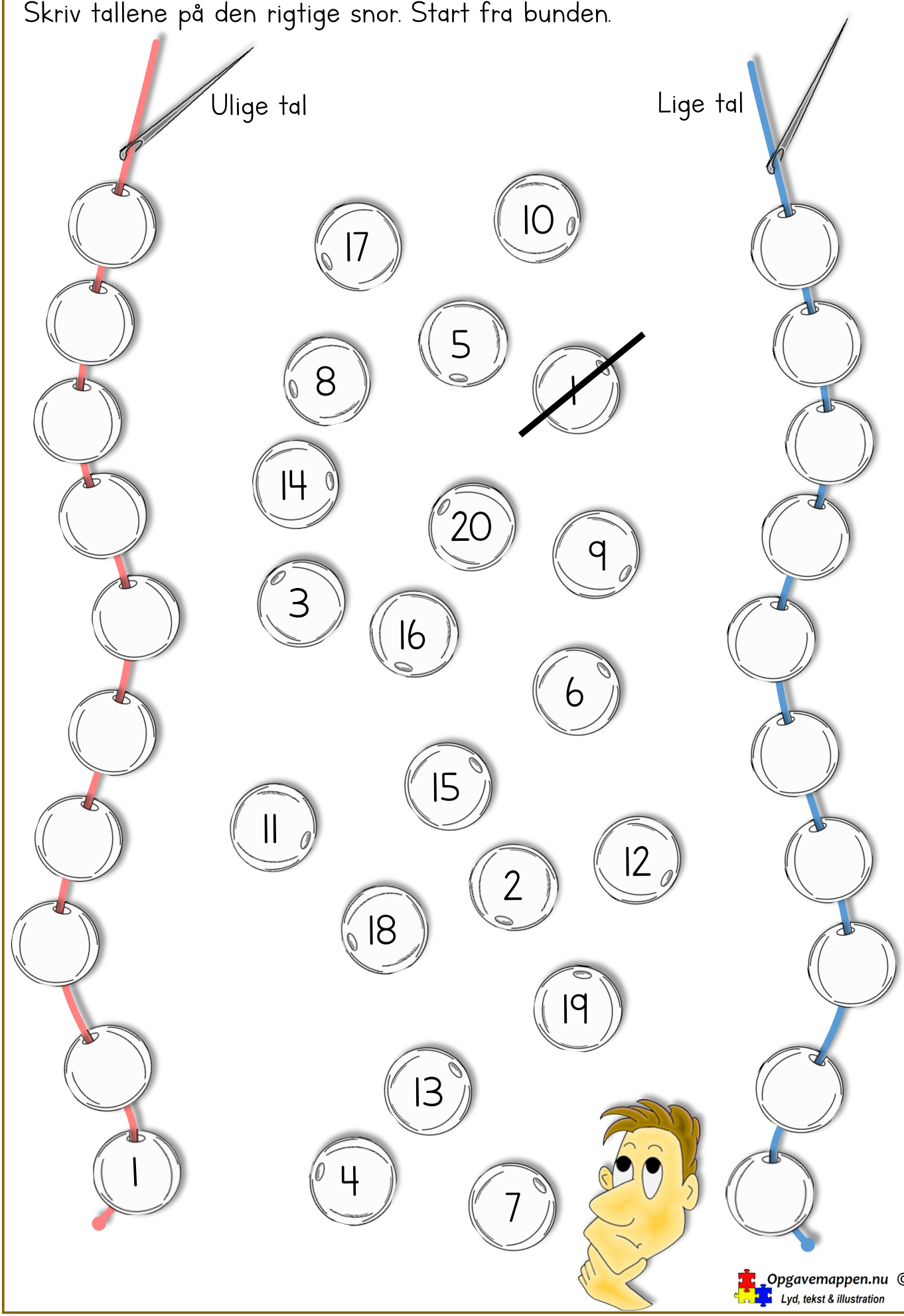

Skriv tallene på den rigtige snor. Start fra bunden.

Størst og mindst

0-20 Talrækkefølgen

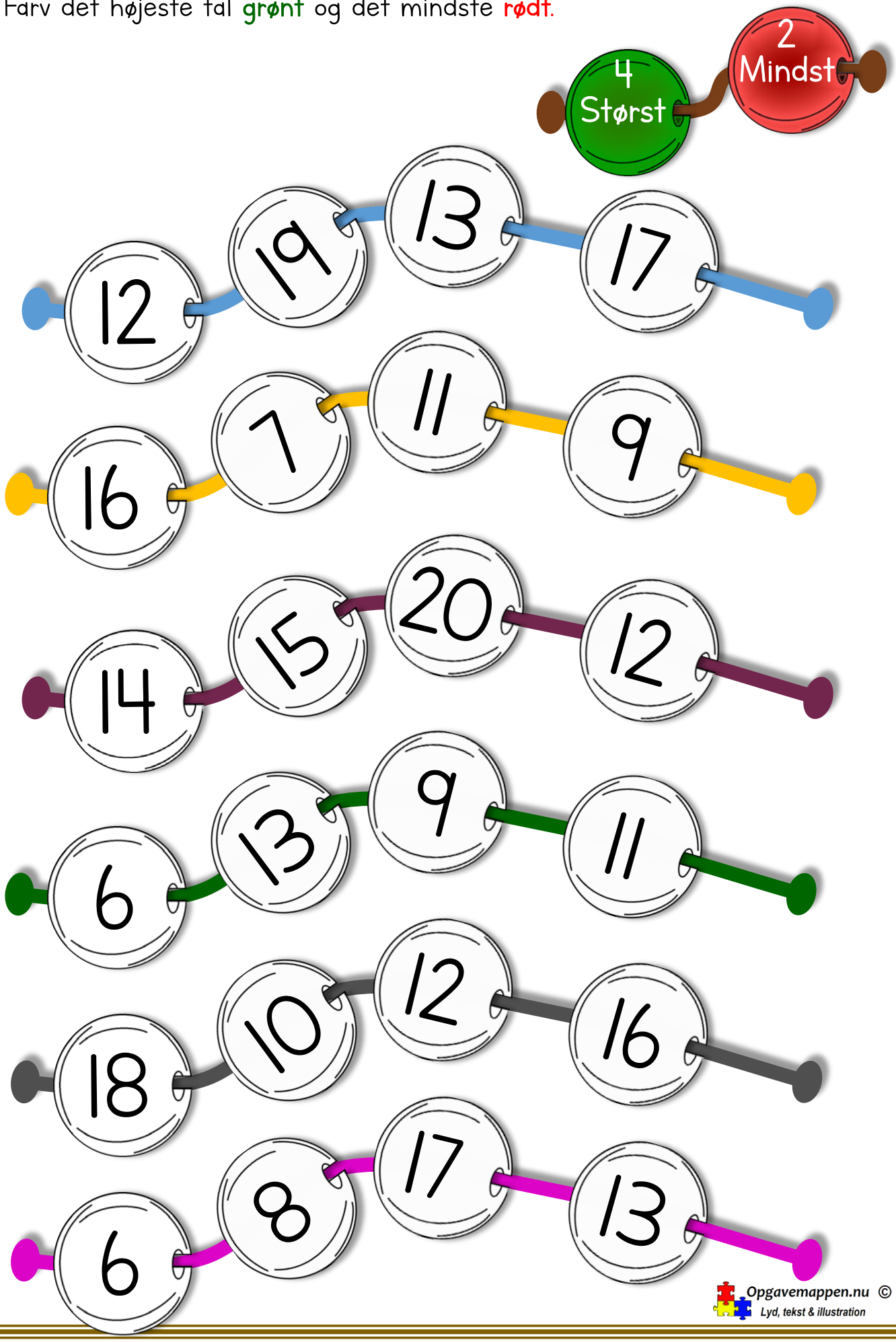

Farv det højeste tal grønt og det mindste rødt.

Opgavemappen.nu ©
Lyd, tekst & illustration

Størst og mindst

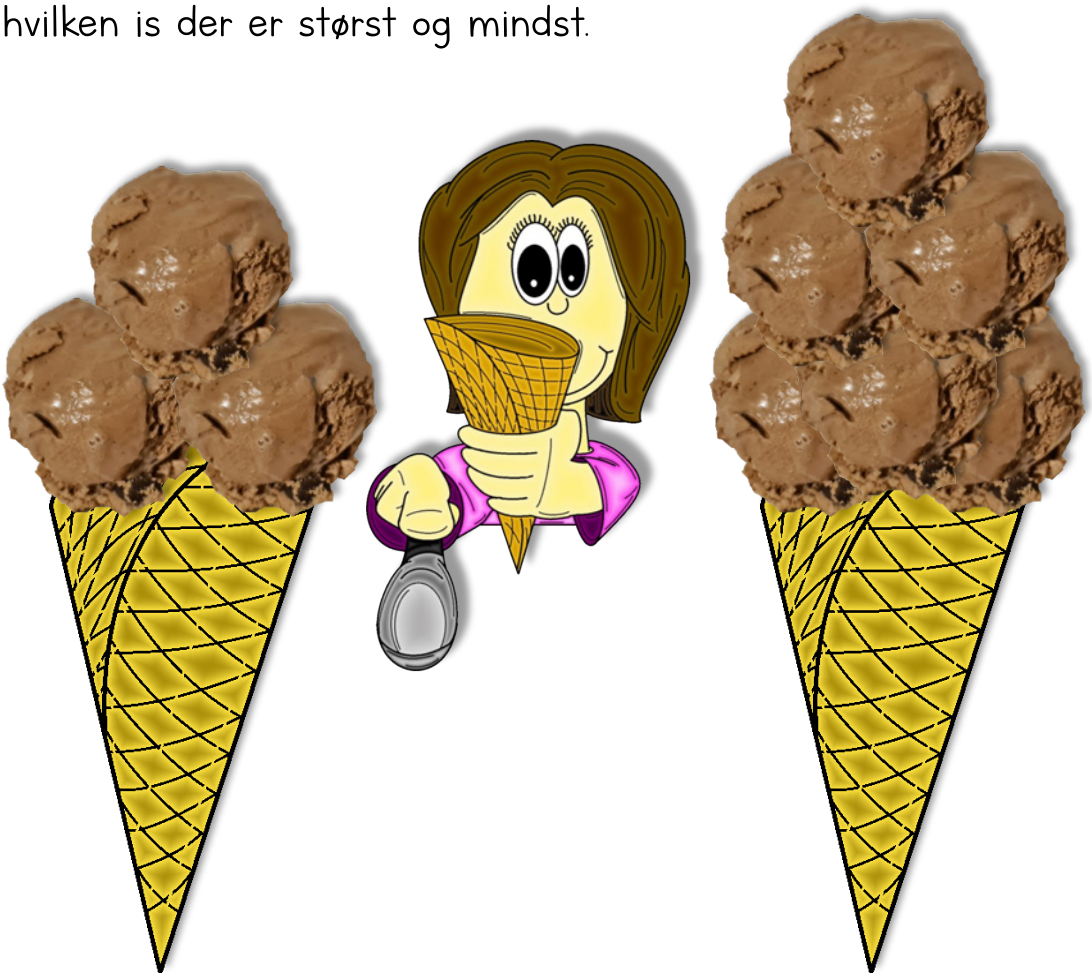

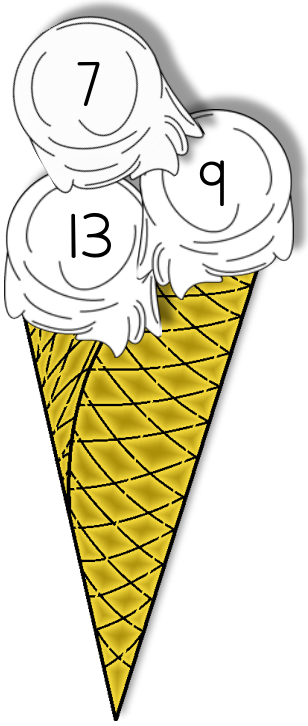

Skriv hvilken is der er størst og mindst.

Isen er _____ Isen er _____

Farv isen i vaflen

Det tal der er størst er grønt

Det tal der er mindst er rødt.

Opgavemappen.nu ©
Lyd, tekst & illustration

Størst og mindst

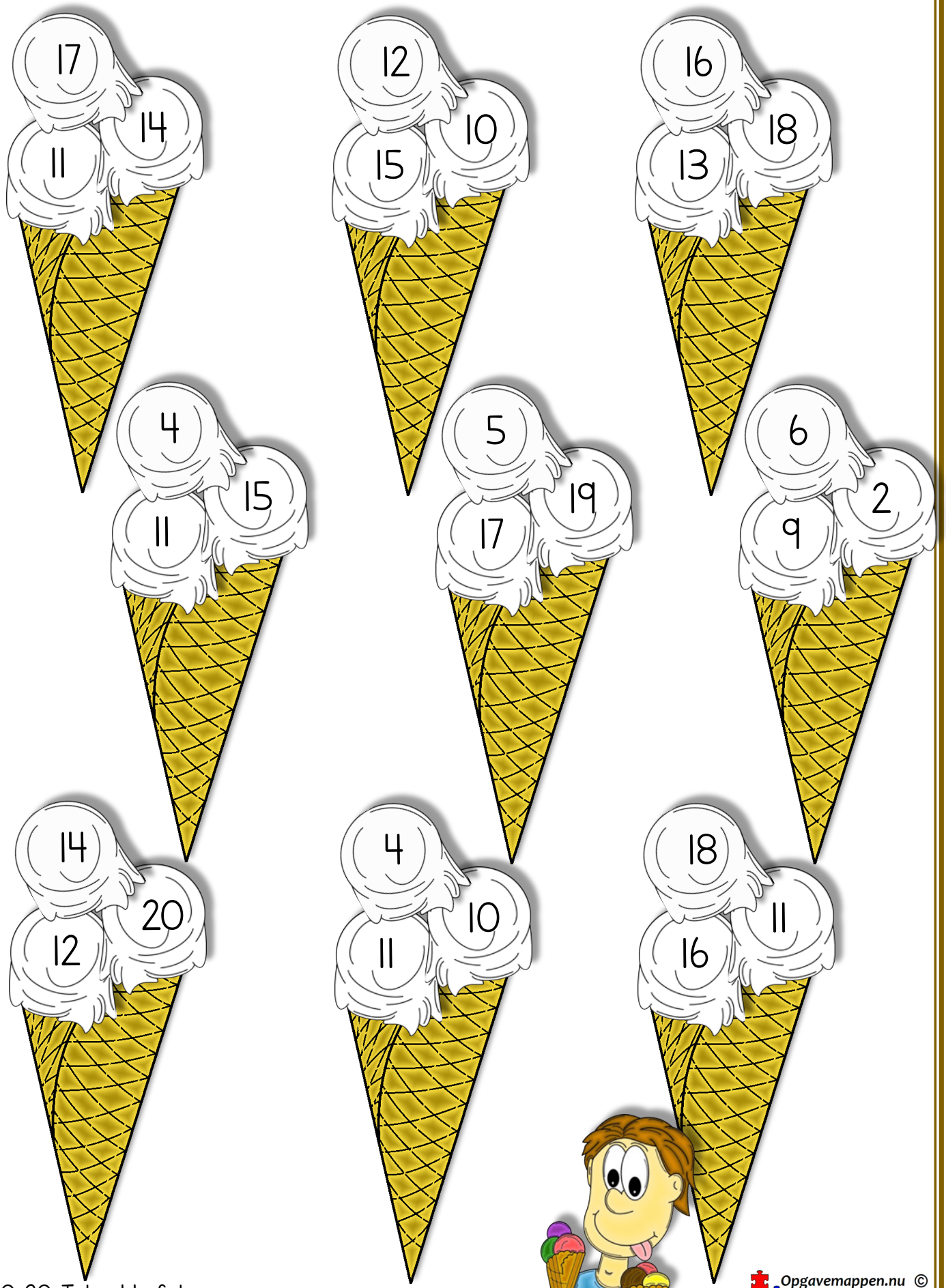

Farv isen. Det tal der er **størst er grønt**. Det tal der er **mindst er rødt**.

0-20 Talrækkefølgen

Opgavemappen.nu ©
Lyd, tekst & illustration

Størst og mindst

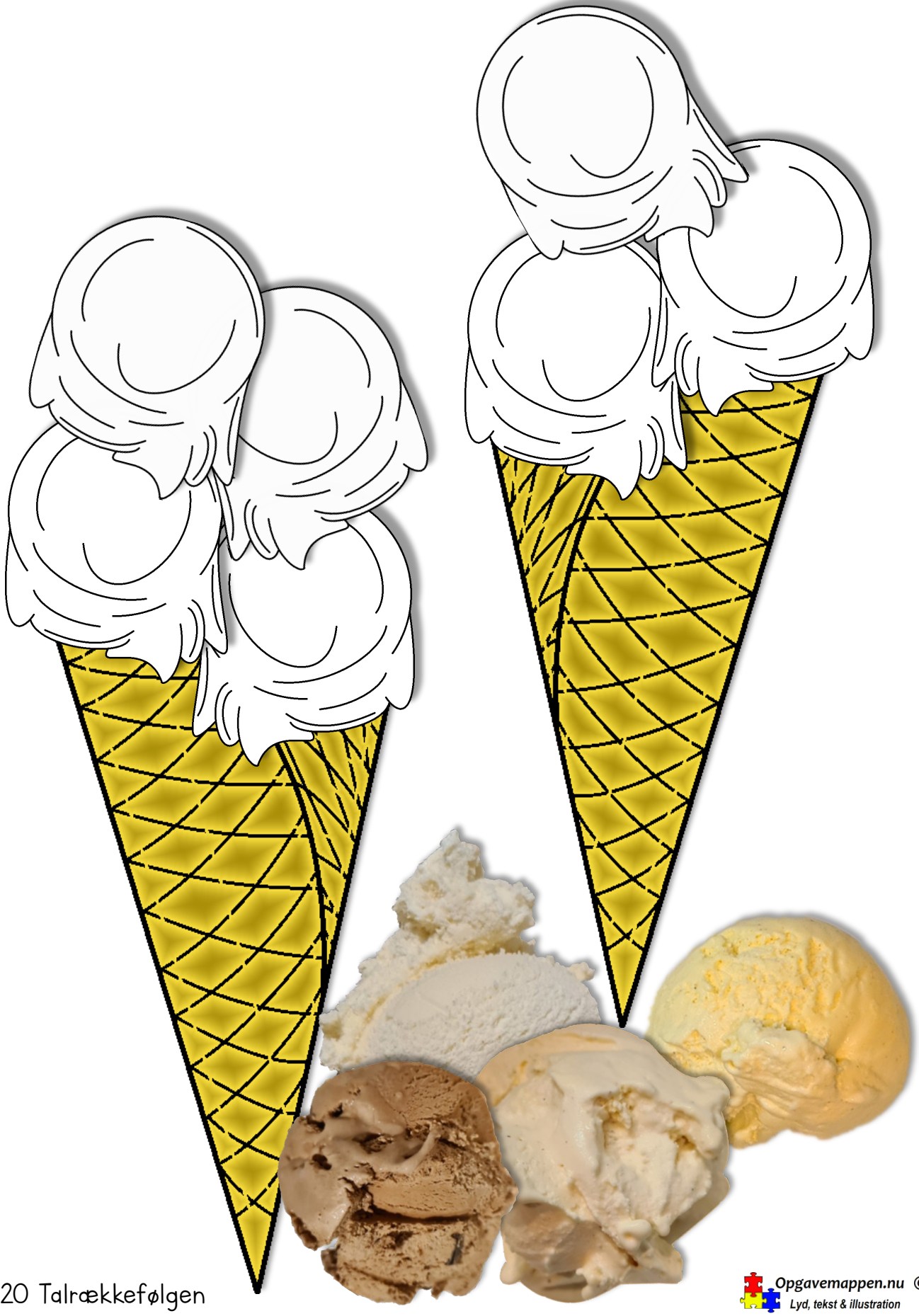

Farv isen. Det tal der er **størst er grønt**. Det tal der er **mindst er rødt**.
Lav din egen is med tal og lad din sidemakker farve din is.

Opgavemappen.nu ©
Lyd, tekst & illustration

Lige og ulige tal

0-20 Talrækkefølgen

Mal din egen is - lige og ulige tal

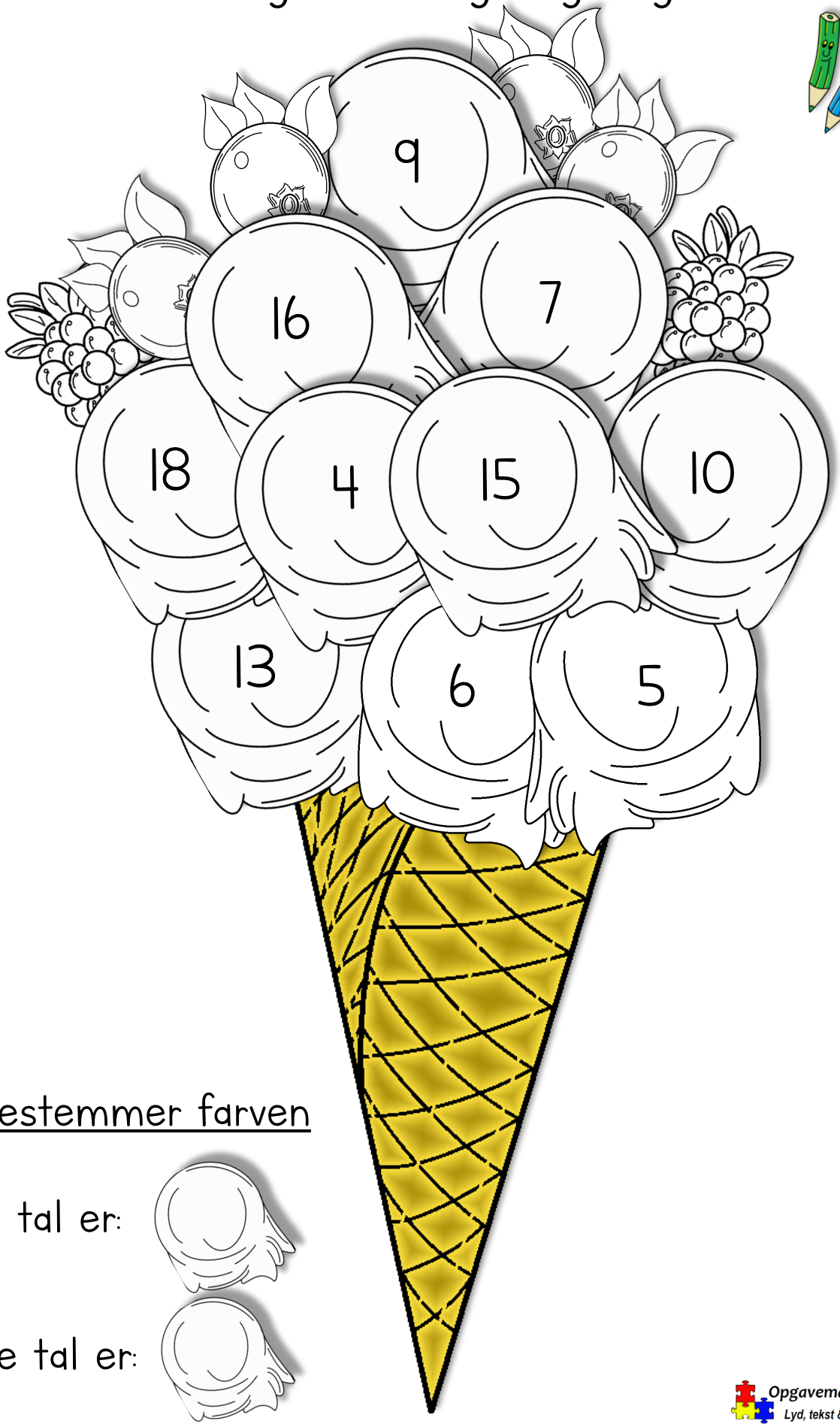

<u>Du bestemmer farven</u>

Lige tal er:

Ulige tal er:

Opgavemappen.nu ©
Lyd, tekst & illustration

Tælle

0-20 Talrækkefølgen

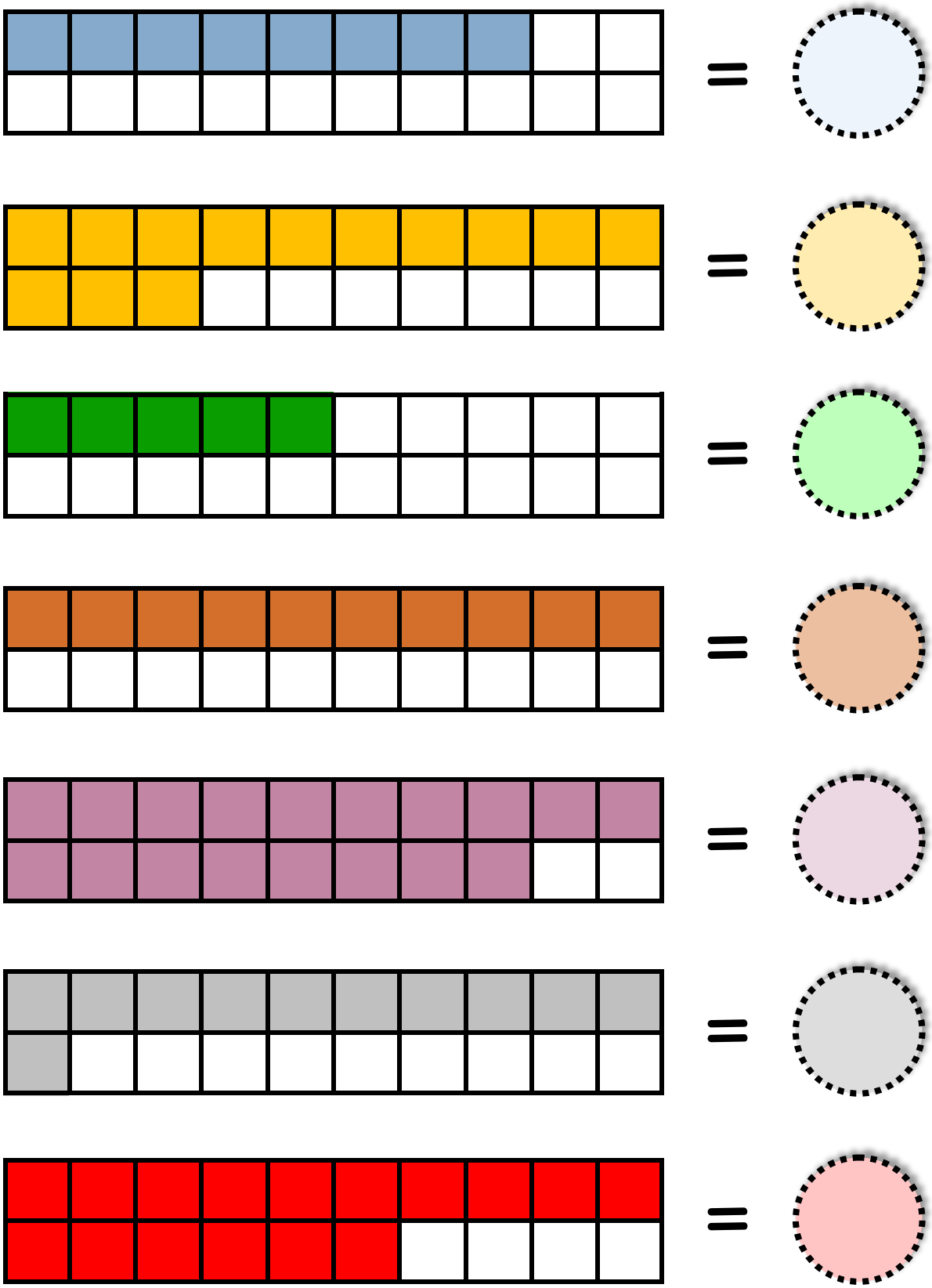

Tæl og skriv det rigtige tal i cirklen.

Opgavemappen.nu ©
Lyd, tekst & illustration

Tælle

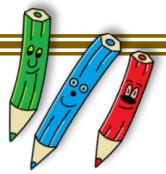

0-20 Talrækkefølgen

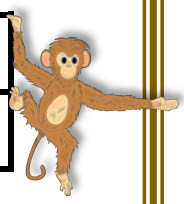

Farv det rigtige antal firkanter.

6 =

16 =

19 =

9 =

12 =

7 =

17 =

Opgavemappen.nu ©
Lyd, tekst & illustration

Størst og mindst

Skriv tallene i den rigtige rækkefølge. Fra det mindste til det største tal.

17 8 12 16 13

19 11 17 10 13

11 8 5 20 3

10 5 13 7 18

4 19 15 13 11

13 16 6 9 7

10 18 13 17 14

13 18 12 11 10

14 5 12 15 19

18 8 12 6 4

Opgavemappen.nu ©
Lyd, tekst & illustration

Tælle

Tæl og sæt streg over de to forkerte tal.

0-20 Talrækkefølgen

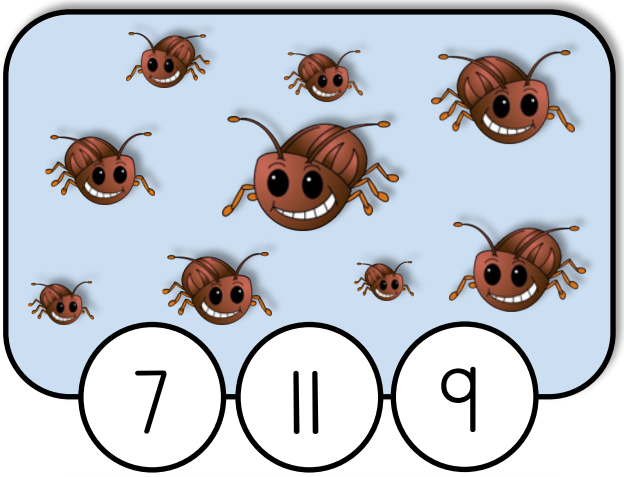

7 11 9

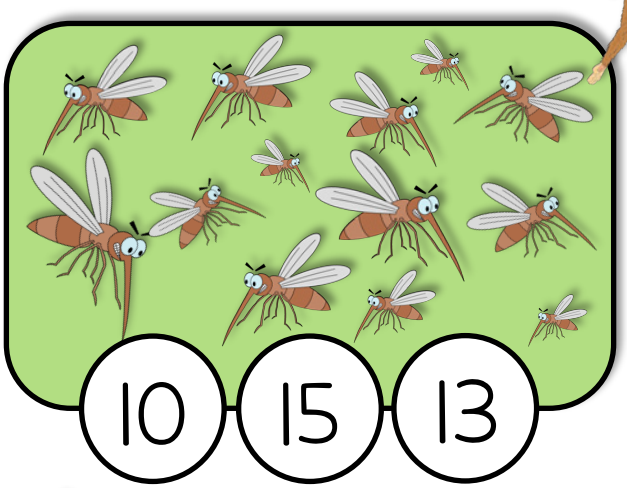

10 15 13

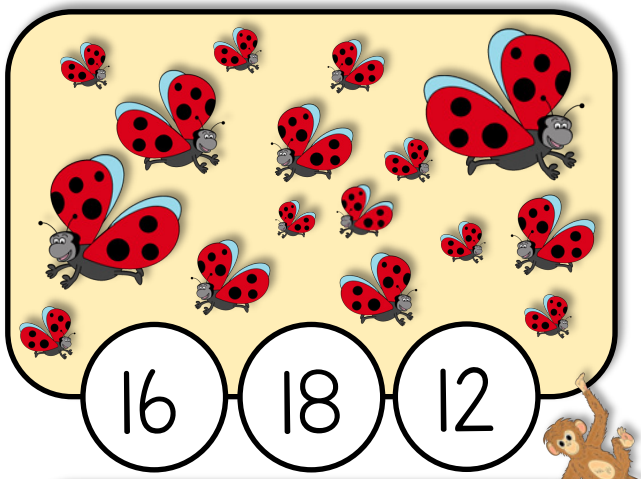

16 18 12

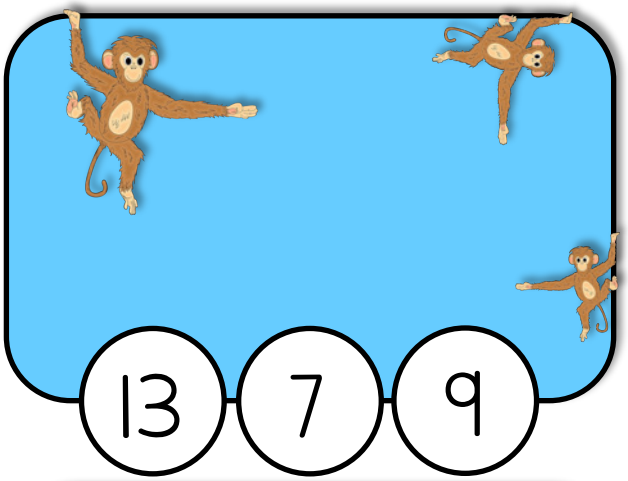

13 7 9

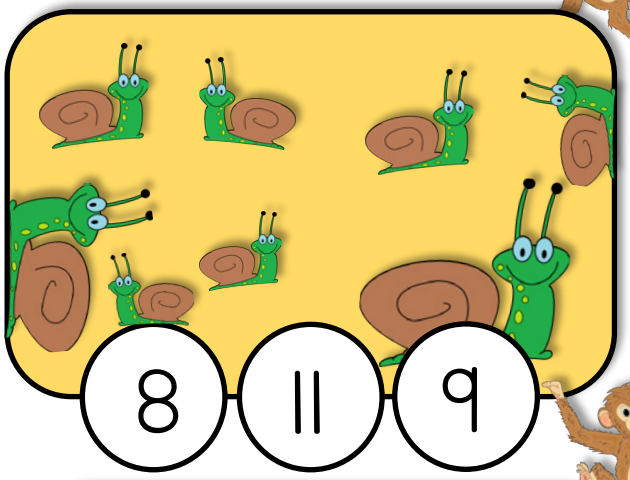

8 11 9

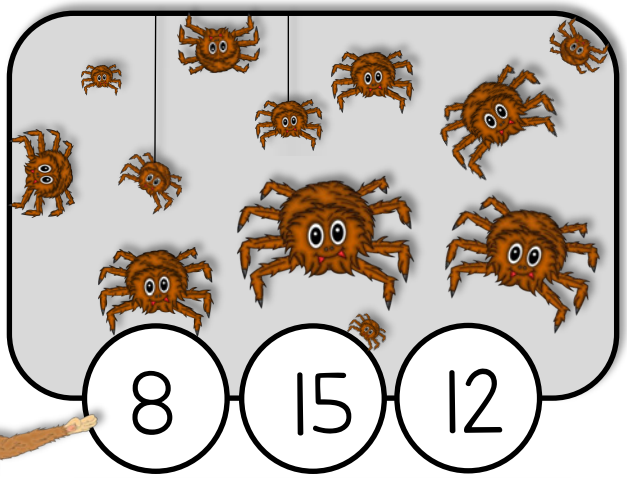

8 15 12

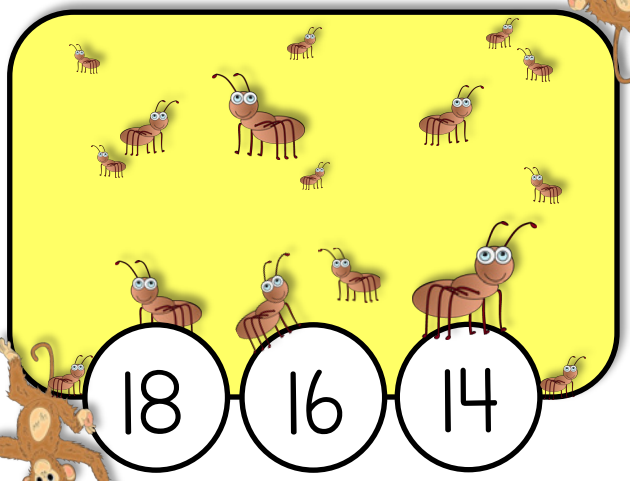

18 16 14

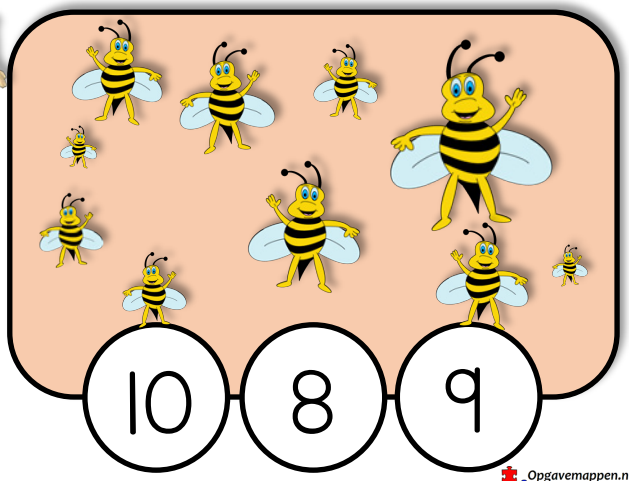

10 8 9

Opgavemappen.nu ©
Lyd, tekst & illustration

Tælle og tallinjen

0-20 Talrækkefølgen

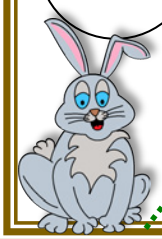

Skriv de manglende tal i cirklerne. "Hop" med samme afstand hele vejen.

0 1 2 3 4 5 6 7 8 9 10 11 12 13 14 15 16 17 18 19 20

1	2	3					
2	4	6					
3	6						
4							
5							
6							

Opgavemappen.nu ©
Lyd, tekst & illustration

Tælle og tallinjen

0-20 Talrækkefølgen

Læs tallet i cirklen og træk en <u>lige streg</u> over til tallinjen.

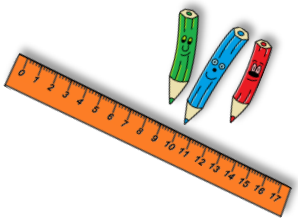

4 8 15 6 13 11

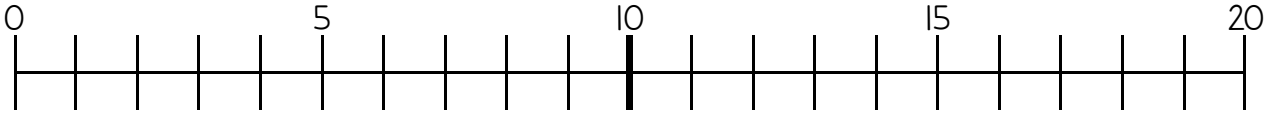

3 10 17 7 12 19

Opgavemappen.nu ©
Lyd, tekst & illustration

Tælle og tallinjen

0-20 Talrækkefølgen

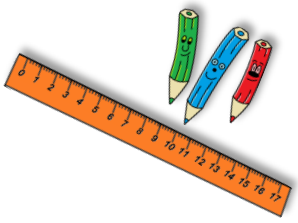

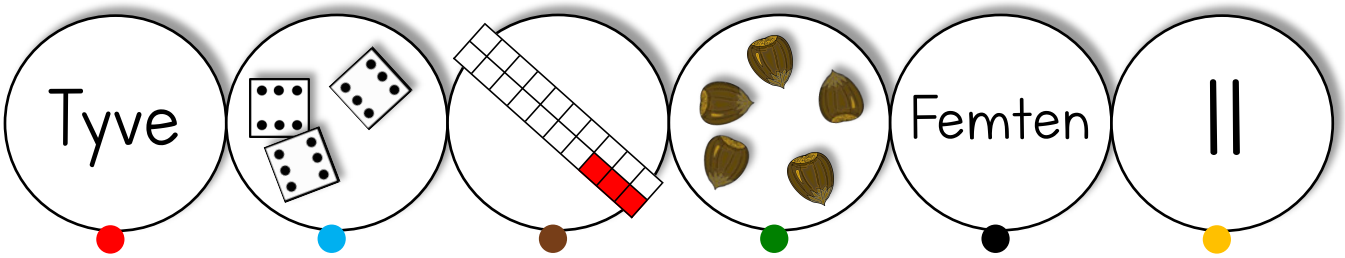

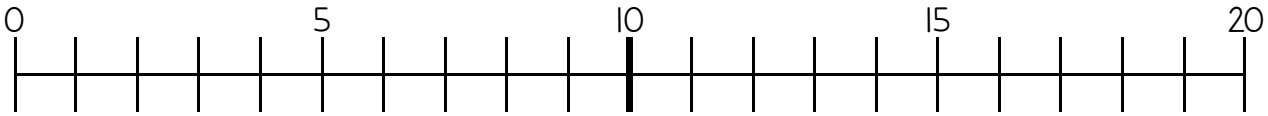

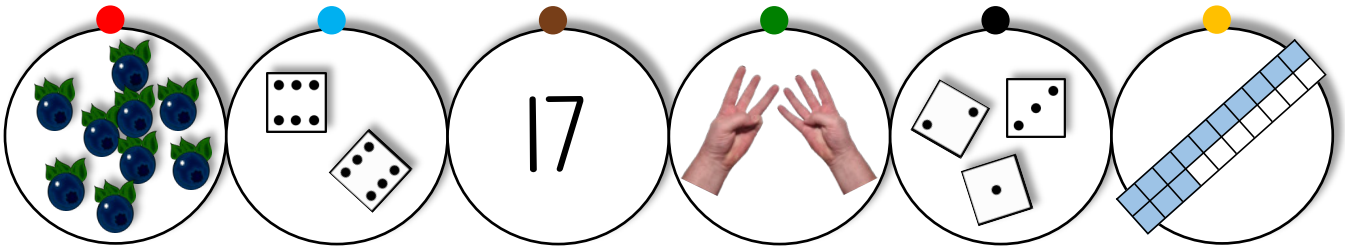

Find tallet i cirklen og træk en <u>lige streg</u> over til tallinjen.

Opgavemappen.nu ©
Lyd, tekst & illustration

Større eller mindre end

0-20 Talrækkefølgen

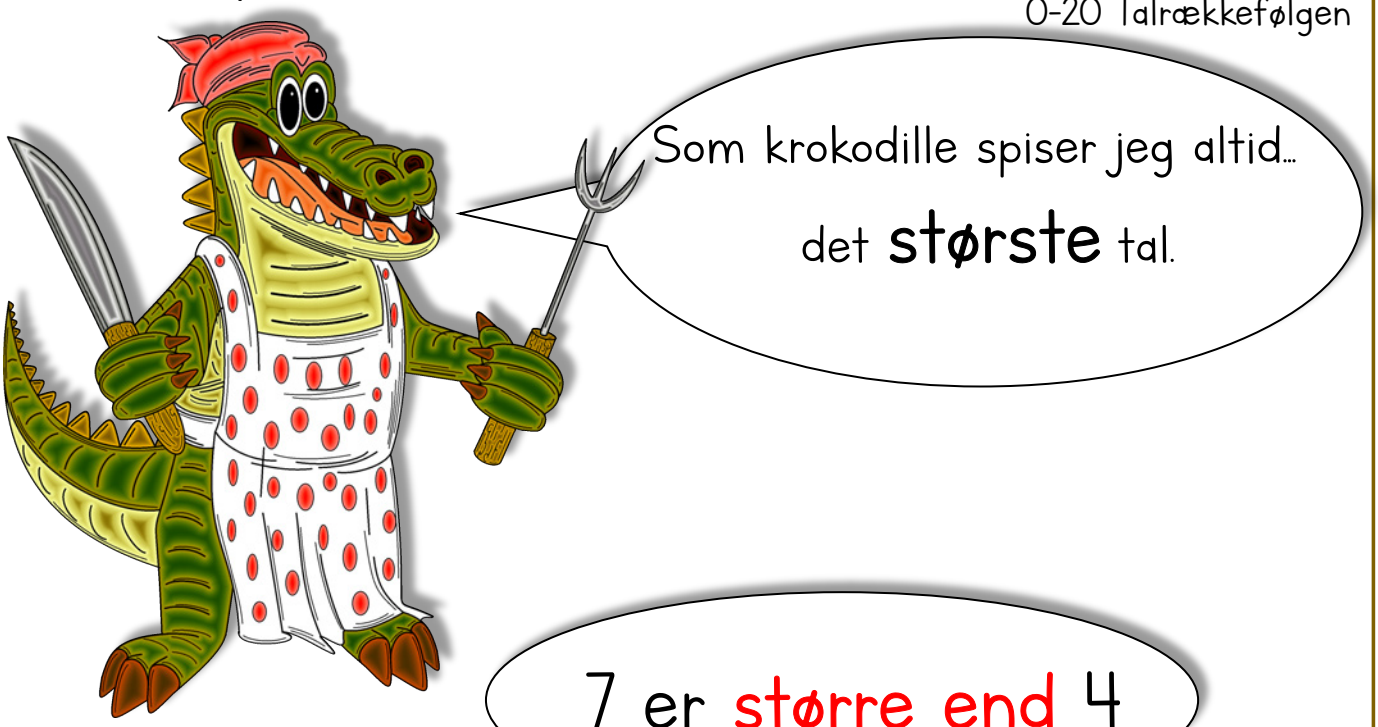

7 er større end 4

7 > 4

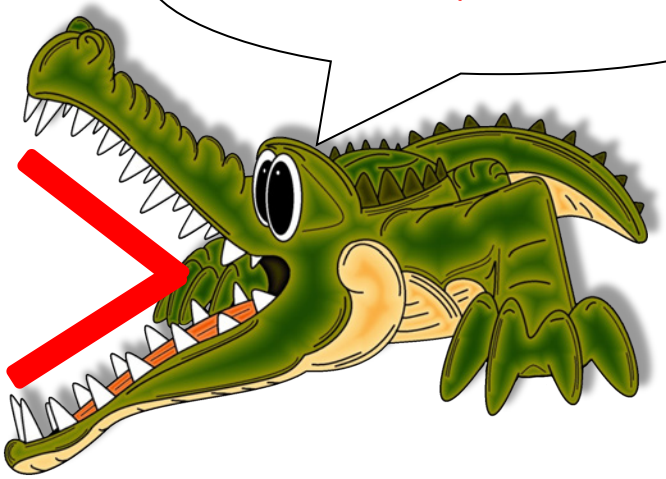

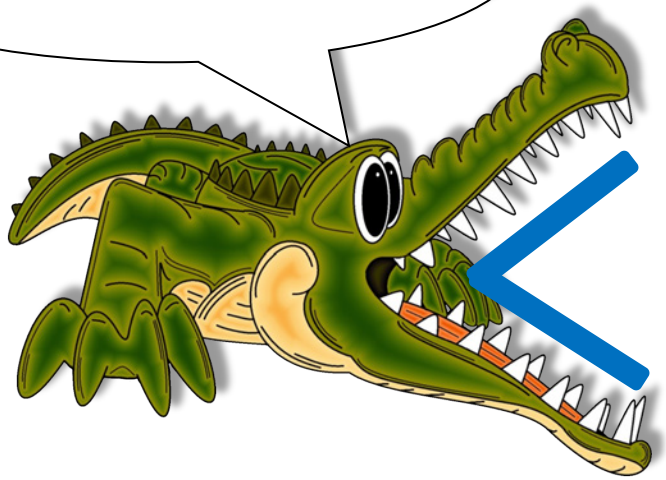

4 er mindre end 7

4 < 7

Opgavemappen.nu ©
Lyd, tekst & illustration

Større eller mindre end

0-20 Talrækkefølgen

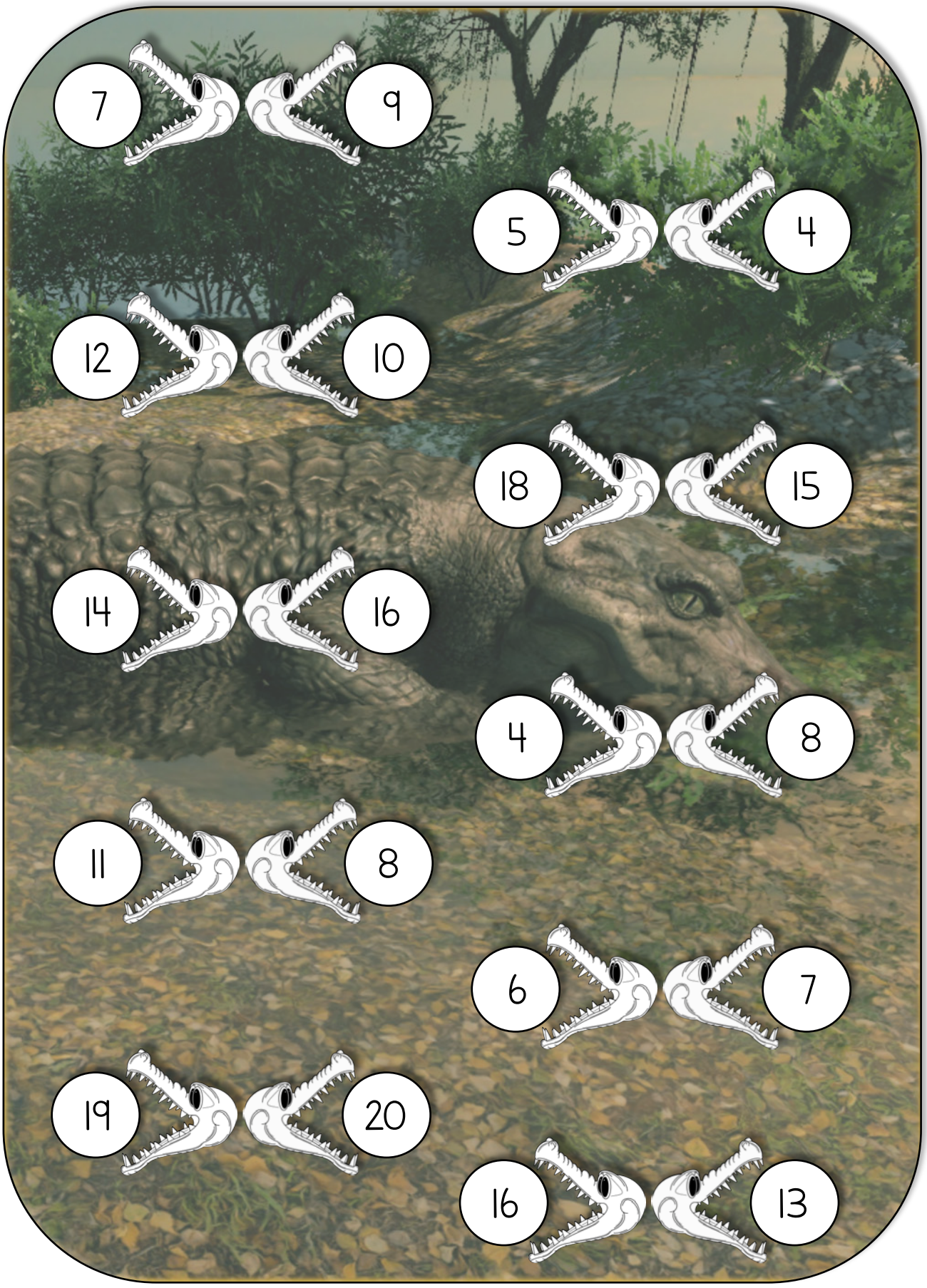

Farv den rigtige krokodille grøn.

Opgavemappen.nu ©
Lyd, tekst & illustration

Større eller mindre end

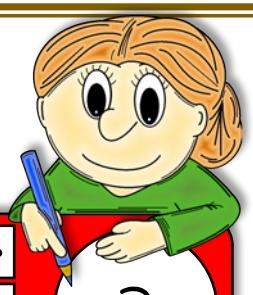

Sæt kryds over de to forkerte regnetegn.

4	> = <	4	6	> = <	3
7	> = <	9	13	> = <	14
14	> = <	17	17	> = <	15
11	> = <	10	12	> = <	18
13	> = <	13	16	> = <	19
17	> = <	15	9	> = <	3
9	> = <	11	16	> = <	20

Opgavemappen.nu ©
Lyd, tekst & illustration